Waitangi Day Activities

A2

A. Get ready to read.

1. National days
Match the country and its national day.

Country	National day
Australia ☐	☐ no official national day
France ☐	☐ July 14th
Ireland ☐	☐ July 4th
The United Kingdom ☐	☐ January 26th
The United States ☐	☐ March 17th
New Zealand ☐	☐ February 6th

2.a. Read the definitions in the help box.

neighbour (n) normally, a person who lives next to you or close to you
census (n) normally every 10 years, the government asks residents to answer questions about where they live, their marriage status, their job, etc
cloud (n) when it rains, there are grey or black clouds.
peace (n) opposite of war / conflict
citizen (n) person who has the nationality of a country and the right to a passport

b. Now fill in the blanks with words from the help box.

A _____ paints an important picture of the characteristics of a country's population.

She couldn't vote in the general election because she wasn't a British _____

Canada is the biggest _____ of the United States.

3. Pronunciation: Write these words in the column corresponding to the pronunciation of the bold letters.

Austr**a**lia ● New Z**ea**land ● n**ei**ghbour ● **i**solated ● emp**i**re ● p**ea**ce ●
c**i**tizen ● p**eo**ple ● sh**ee**p ● ch**ie**f ● fl**y** ● **i**sland ● W**ai**tangi

/iː/ tree	/ɪ/ big	/aɪə/ fire	/aɪ/ my	/eɪ/ cake

B. The Geography of New Zealand..

*1.

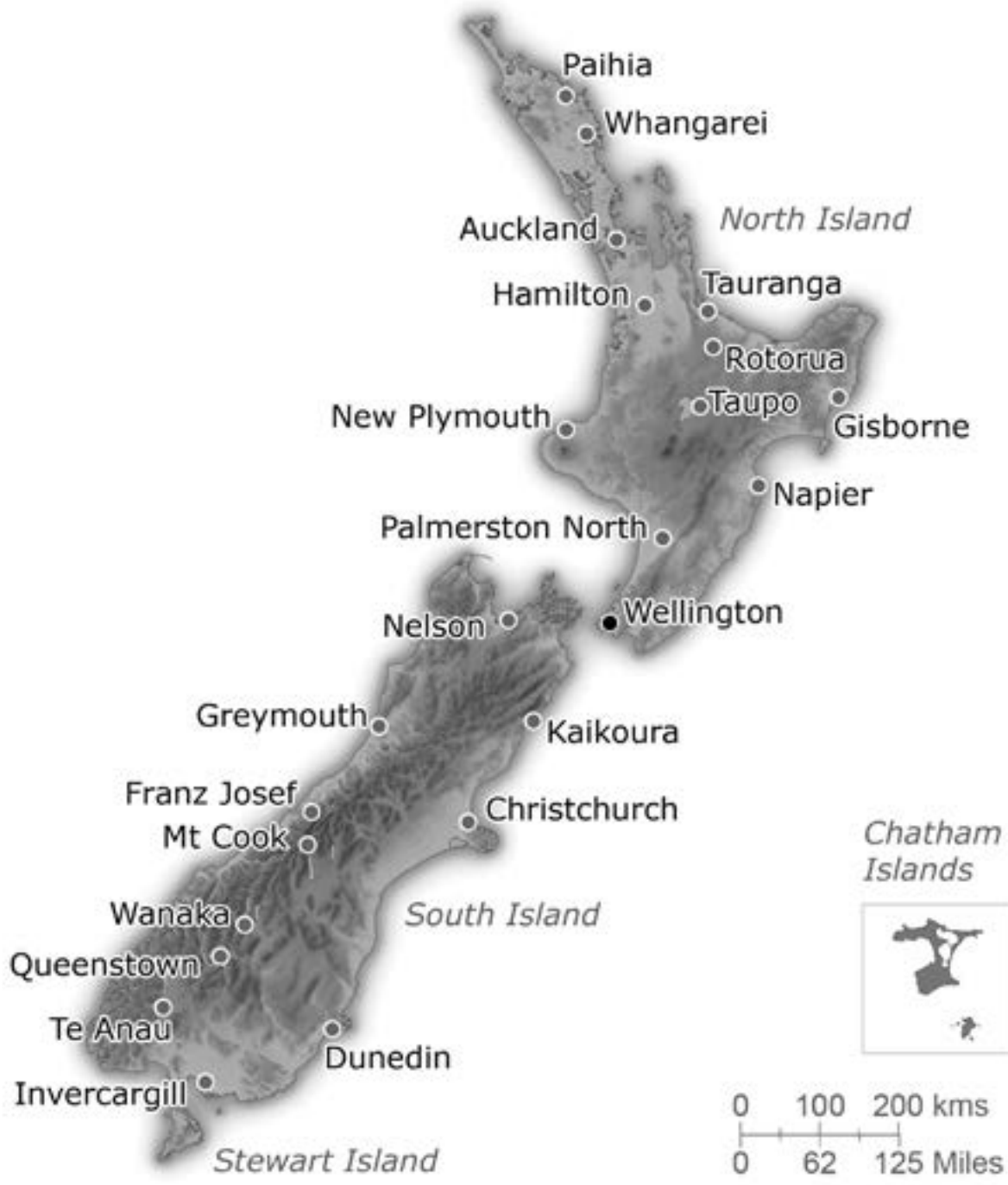

Look at the map of New Zealand and say all you can.*

2. Find the missing words in this presentation.

New Zealand is located in the_____Ocean. It's made up of three main_____

and a lot of small ones. The largest is_____ There are lots of mountains

in the _____The capital city of New Zealand is _____.

3. Read the first three paragraphs.
Tick the right box(es).

☐ **a 1.** Australia is 4,000 km long.
☐ **2.** New Zealand is 4,000 km long.
☐ **3.** The distance between New Zealand and Australia is more than 4,000 km.
☐ **4.** Australia is very close to New Zealand.

☐ **b 1.** Kiwi is short for kiwifruit.
☐ **2.** Kiwi is the name of a bird.
☐ **3.** Kiwi is a nickname for people in New Zealand.
☐ **4.** Kiwis fly all over the country.

4. In your opinion, which words are the most important in the description of New Zealand?

_____ and _____

5. The population of New Zealand is about 4.8 million. Can you guess the number of sheep?

a. There are about _____

b. Where did you find the information in the text?

_____

C. The history of New Zealand.
Read the rest of the text.

1. Find information about the Maori.

a. When did they arrive in New Zealand?

_____

b. Where did they live before?

_____

c. Did they walk to New Zealand?

_____

2. Fill in this grid.

Date of arrival	Around._____	1642	1769
People	Maori (from_____)	Dutch explorer Abel Tasman (from Holland)	Captain James Cook (from Britain)
Name for the country		Nieuw Zeeland	

3.a. Now you can answer this question: Who are the Maori?

_____

b. How many Maori are there in New Zealand now?

There are about _____

c. Where did you find the information in the text?

_____

4. Write a short presentation of the population of New Zealand using the information you found.

First, _____

_____

Then, _____

_____

After that, _____

_____

Today, _____

_____

D. Waitangi Day.

1.

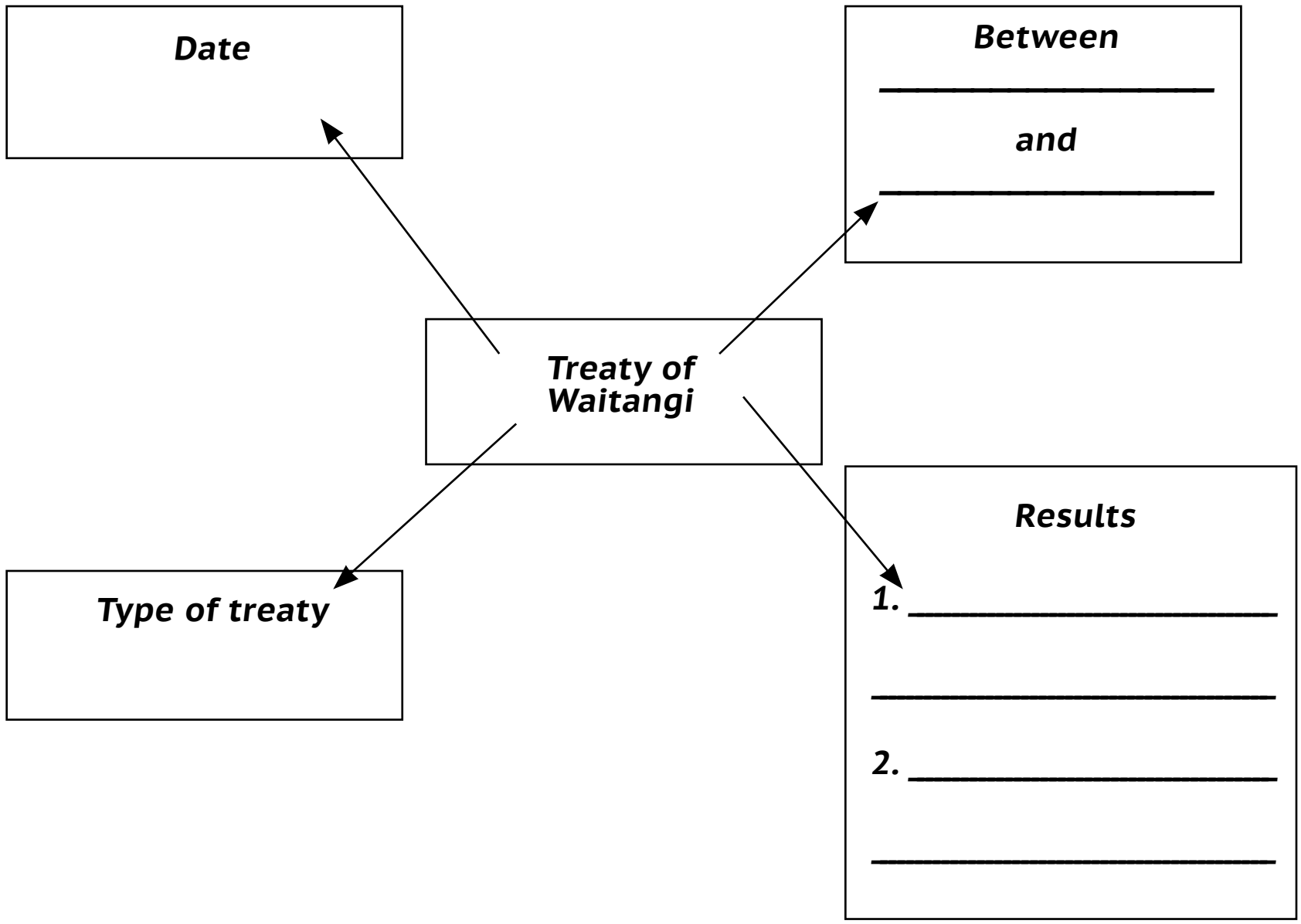

Fill in this mindmap.

2.a. Finish this sentence by ticking the right box.

After the treaty was signed, New Zealand became

☐ a Maori country ☐ a British colony ☐ a *Pakeha* country ☐ an independent country

b. What happened in 1906?

_____

c. Finish this sentence by ticking the right box.

After 1906,

☐ Maori culture was respected by the white population of New Zealand.

☐ Maori culture was not respected by the white population of New Zealand.

☐ Maori became very important members of the community in New Zealand.

Express your opinion.
Here is some information for you:
In 1985 the Maori language became one of the official languages of New Zealand.
So, do you think the Maori's situation today is
☐ ***more difficult than in the past*** ☐ ***better than in the past***
☐ ***not better than in the past?***
Justify your answer with examples taken from the text.
I think _____

_____

_____